MATEMATIK

TAHAP AWAL 3

TEMA 8.4 - TOLAK 1 - 20

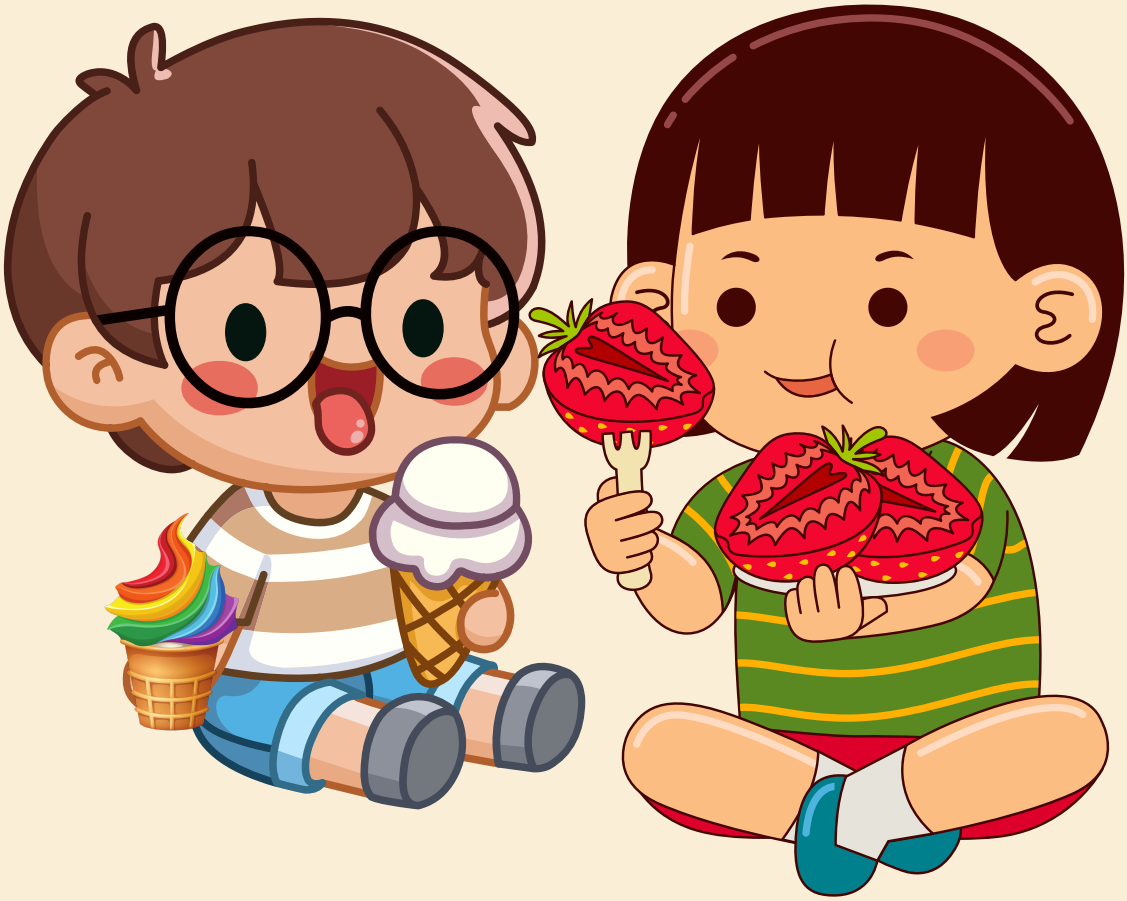

NAMA:

TOLAK 1 –20

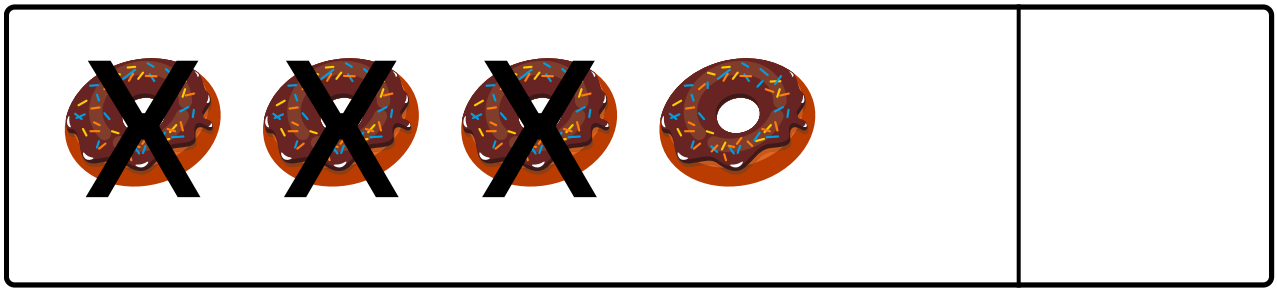

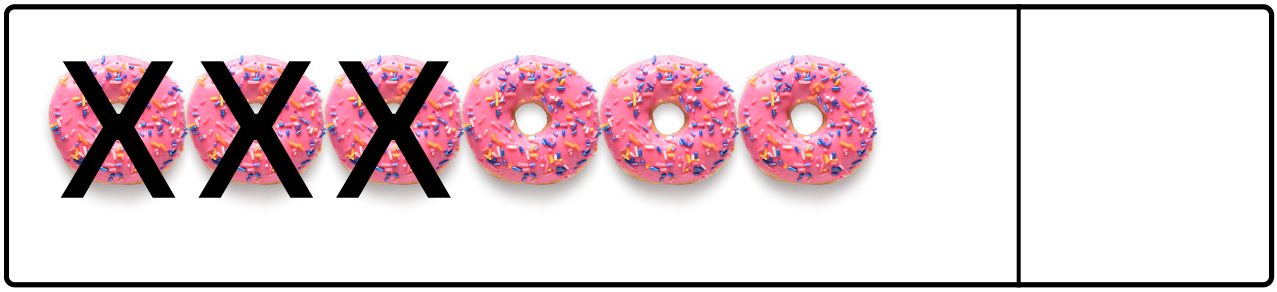

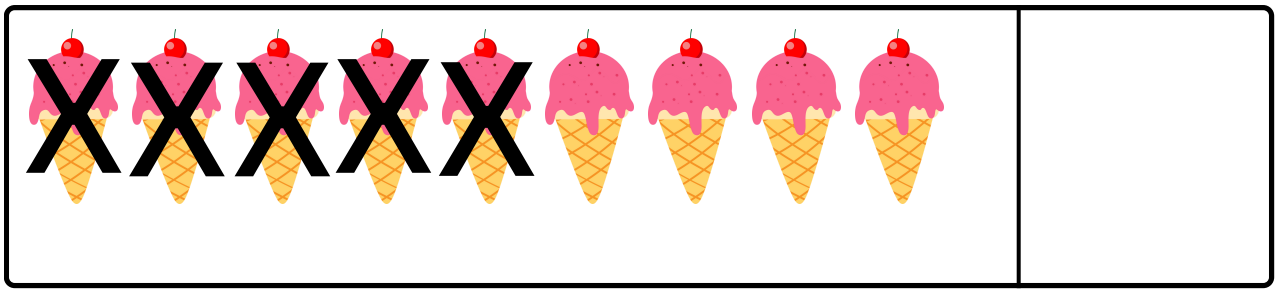

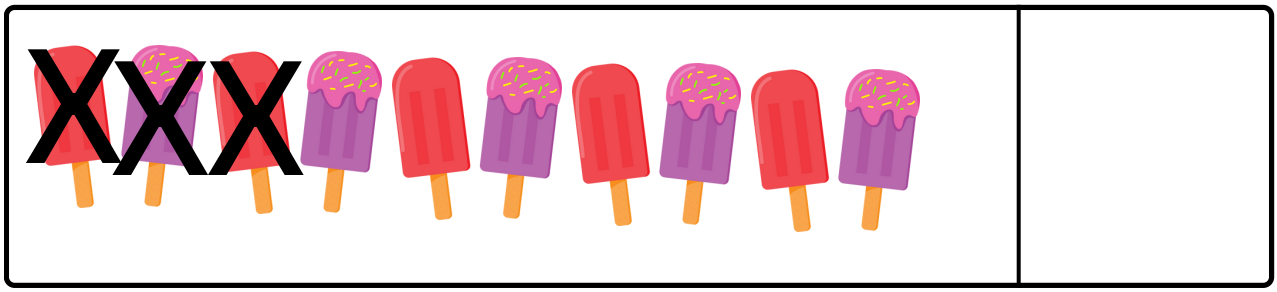

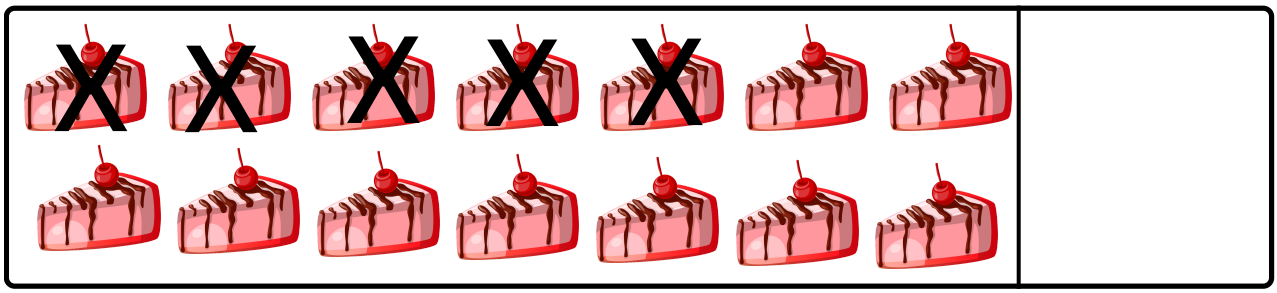

Tolak dan tulis jawapan yang betul.

TOLAK 1 –20

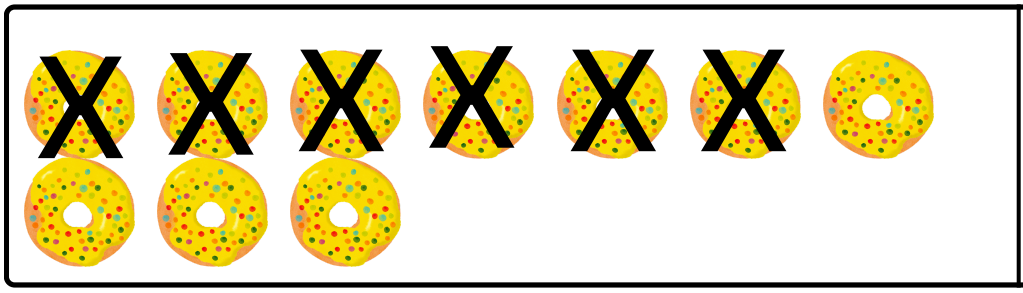

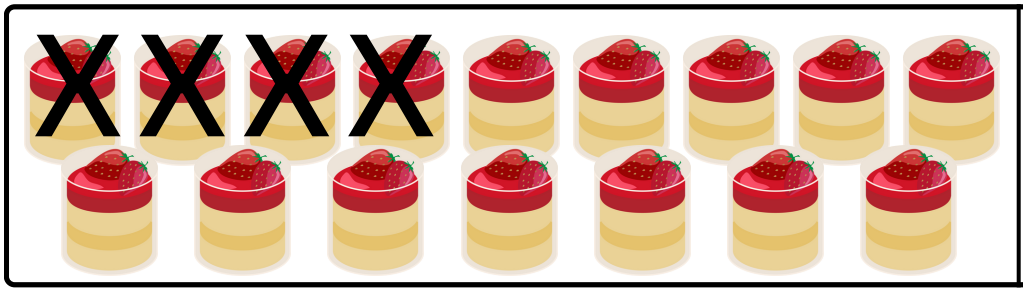

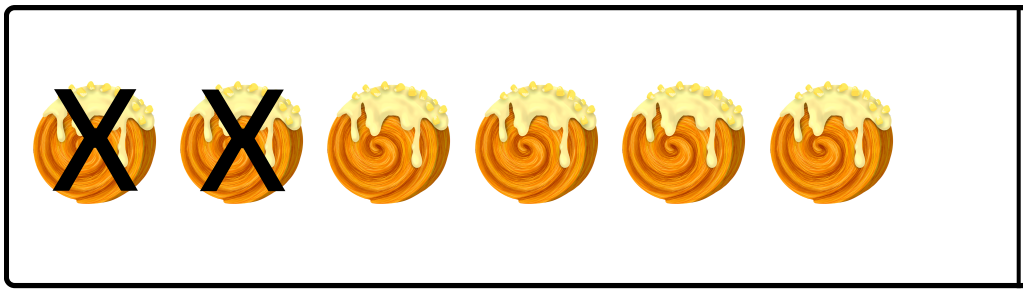

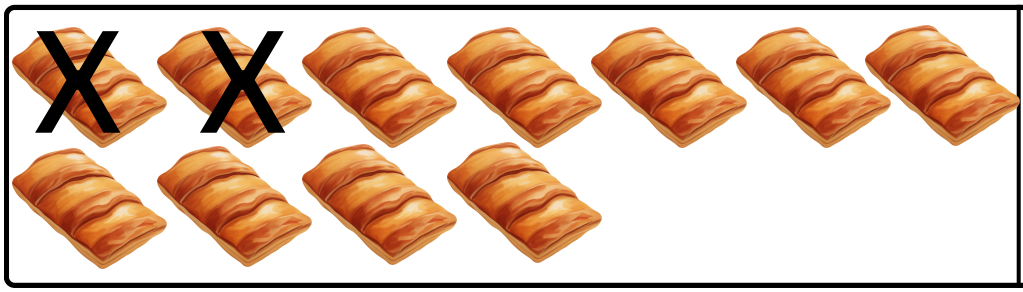

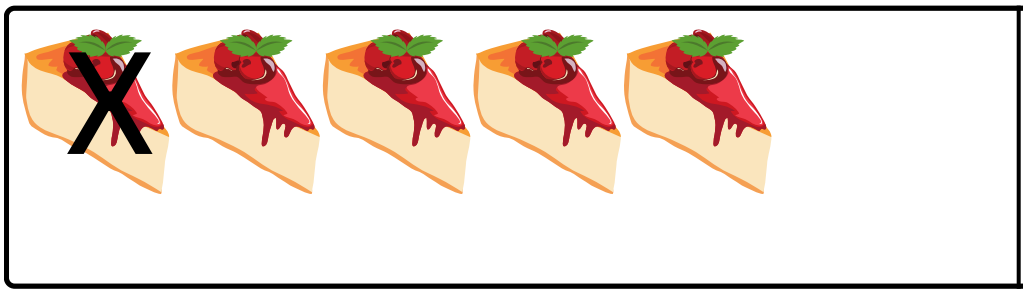

Tolak dan tulis jawapan yang betul.