



TAMBAH 1-20


Kira hasil tambah dan tulis jawapan yang betul.

 A visual representation of the addition problem. On the left, there are 9 cucurbit (green vegetables) arranged in two rows: the top row has 4 and the bottom row has 5. To the right of the cucurbit is a plus sign (+). Further right are 3 tomatoes (red vegetables) arranged in two rows: the top row has 2 and the bottom row has 1.	
$9 + 3 =$	


 A visual representation of the addition problem. On the left, there are 5 apples (green fruits) arranged in two rows: the top row has 3 and the bottom row has 2. To the right of the apples is a plus sign (+). Further right are 4 watermelon slices (red fruits) arranged in three rows: the top row has 2, the middle row has 2, and the bottom row has 1.	
$5 + 4 =$	

TAMBAH 1-20

Kira hasil tambah dan tulis jawapan yang betul.




$$5 + 12$$




$$8 + 4 =$$

TAMBAH 1-20

Kira hasil tambah dan tulis jawapan yang betul.

	
$11 + 6 =$	

	
$13 + 5 =$	