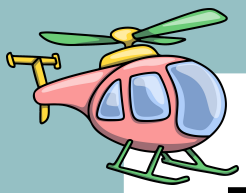

MATEMATIK

TAHAP AWAL 3

TEMA 7.4 - TAMBAH 1 - 20

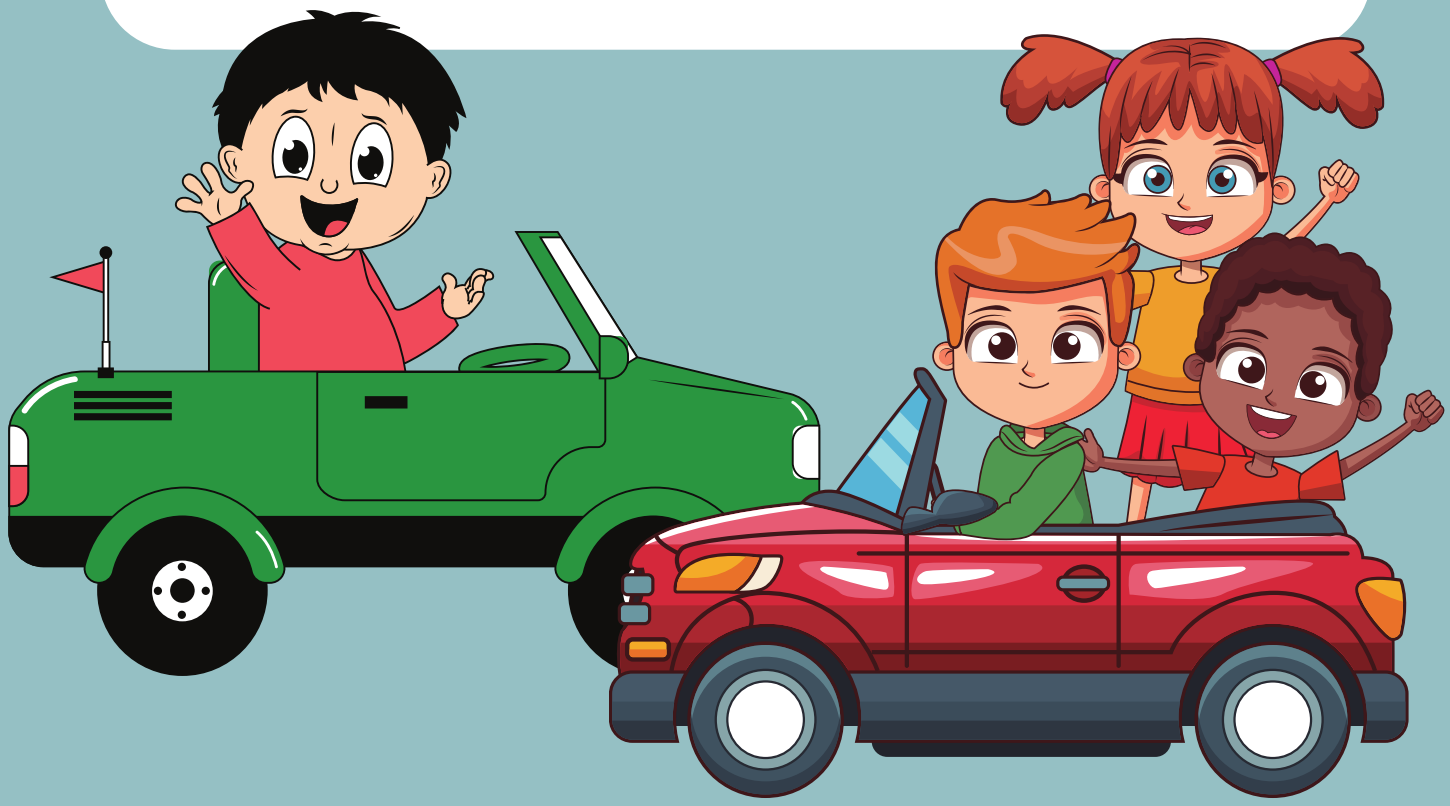

NAMA:

_____

TAMBAH 1 –20

Kira hasil tambah dan tulis jawapan yang betul.

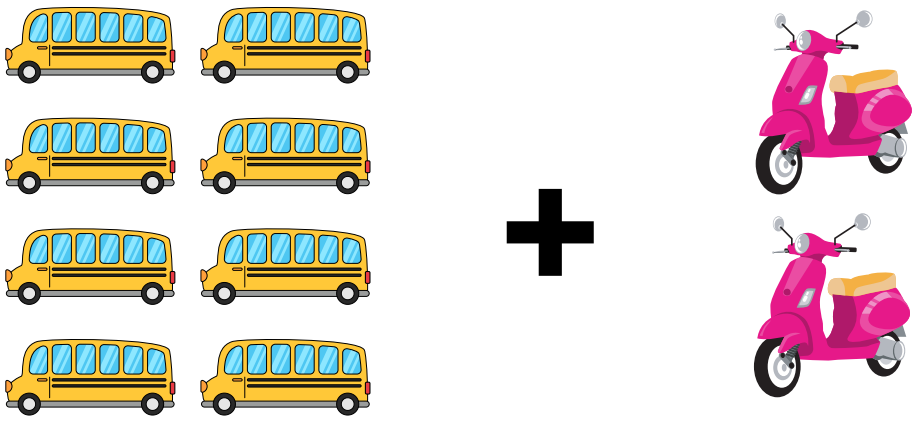

8 + 2 =	

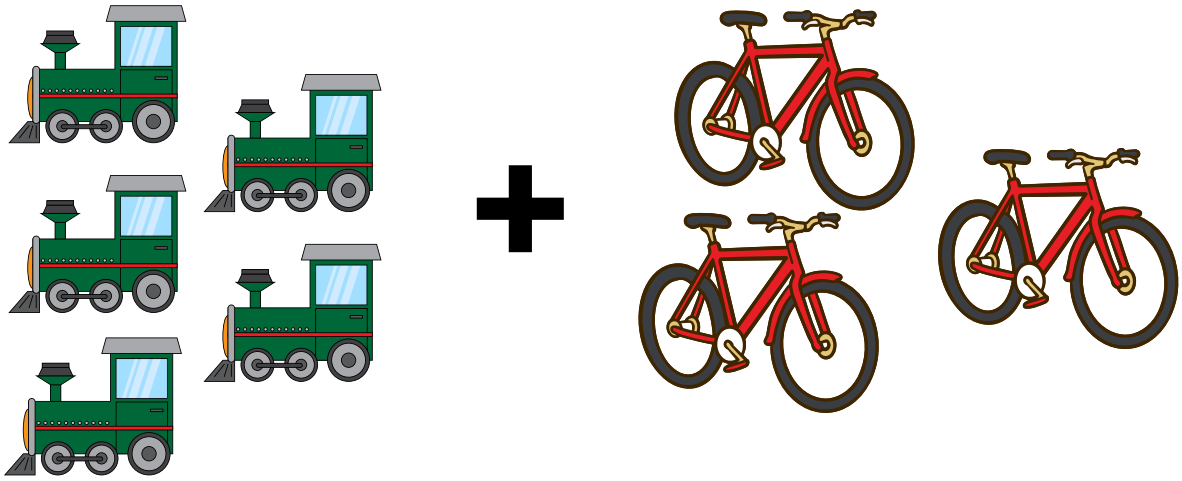

5 - 3 =	

TAMBAH 1 – 20

Kira hasil tambah dan tulis jawapan yang betul.

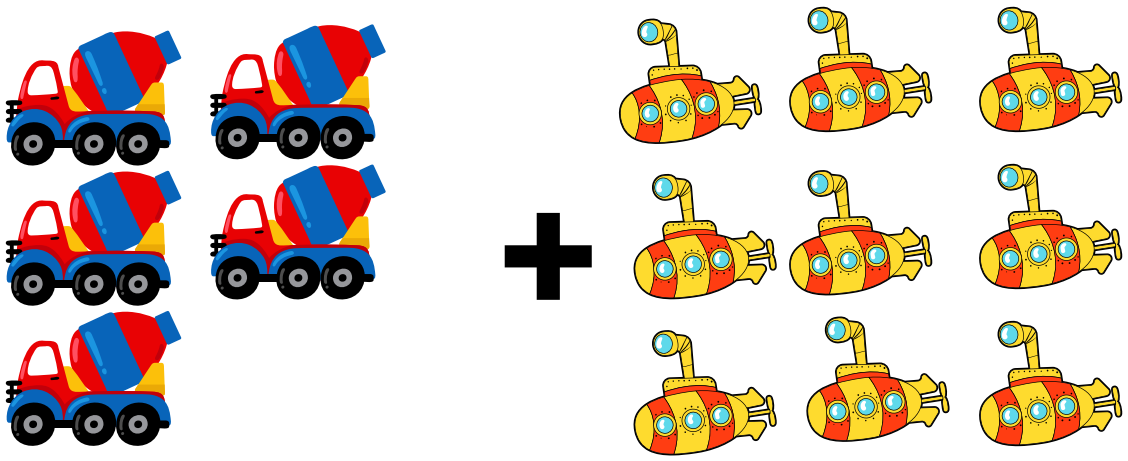

5 + 9 =	

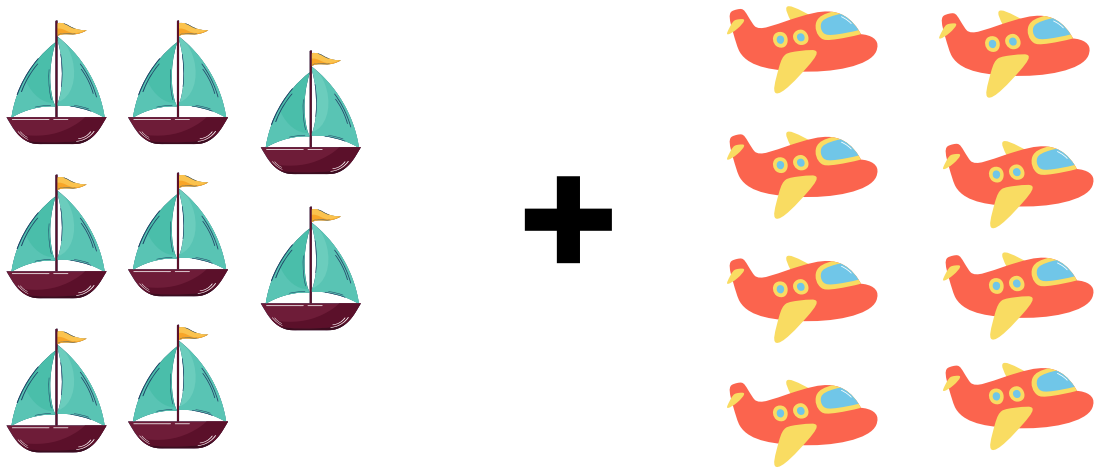

8 + 8 =	