
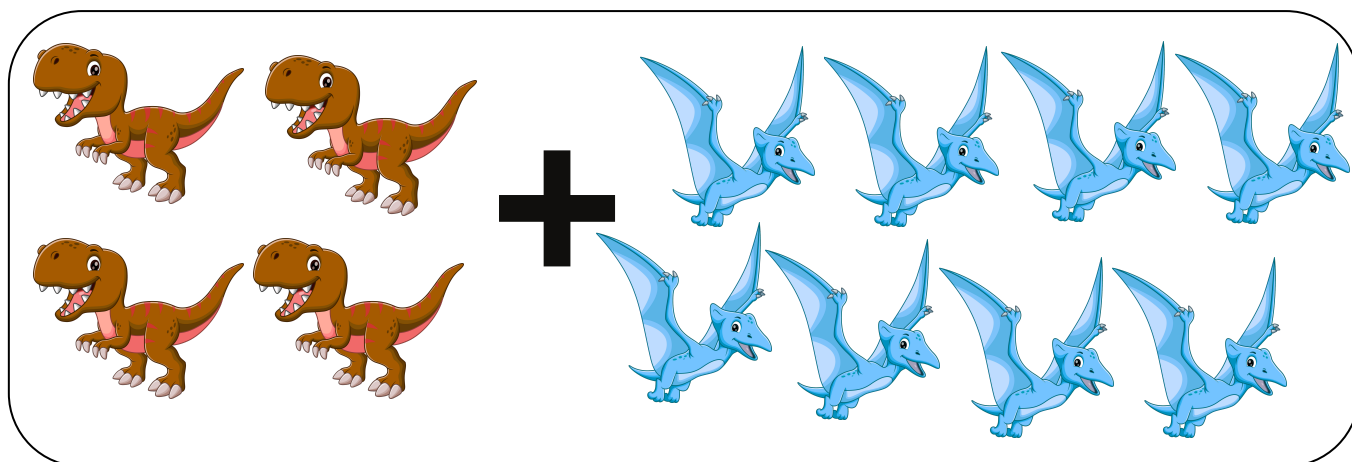





# MARI MENGIIRA

Kira dan tulis jawapan dalam kotak yang disediakan.




# MARI MENGIIRA

Kira dan tulis jawapan dalam kotak yang disediakan.




+  =




+  =

# MARI MENGIIRA

Kira dan tulis jawapan dalam kotak yang disediakan.



$$\square + \square = \square$$



$$\square + \square = \square$$