

MATEMATIK

TAHAP AWAL 3



TEMA 5.1 - MENGENAL NOMBOR 11- 20

NAMA:



JEJAKI NOMBOR

kira dan warnakan gambar di bawah.





sebelas

jejaki nombor

Four sets of handwriting practice lines. Each set consists of a solid top line, a dashed middle line, and a solid bottom line. Vertical dotted lines divide each set into eight equal-width columns for tracing practice.

JEJAKI NOMBOR

kira dan warnkan gambar di bawah.



dua belas

Jejaki nombor

