MATEMATIK

TAHAP AWAL 3

TEMA 4.4- TOLAK

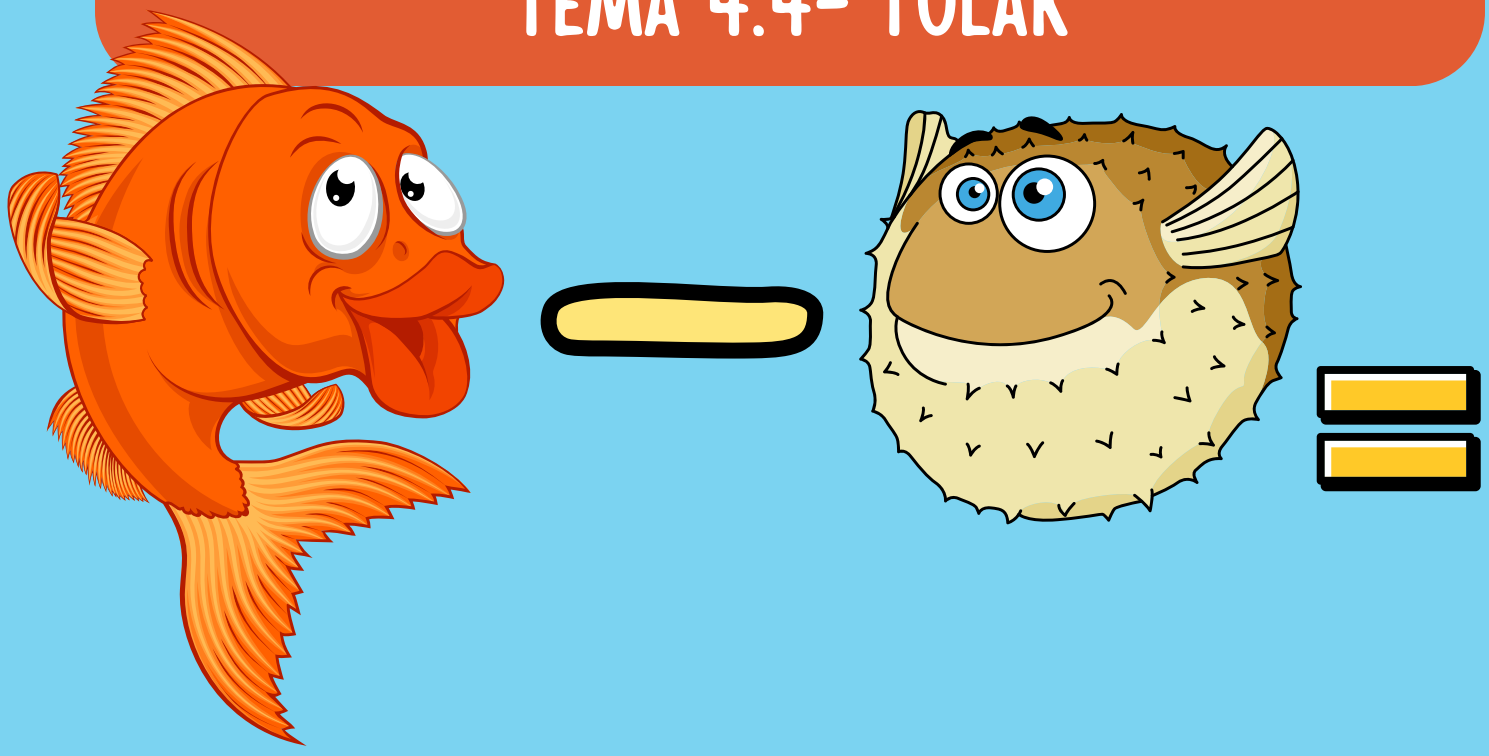

Nama : _____

TOLAK

Gariskan pada jawapan yang betul.

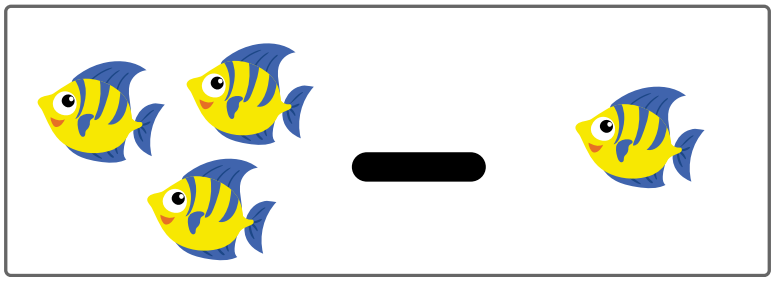

• 1

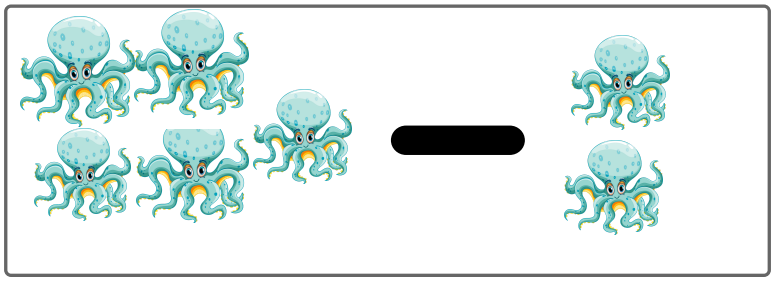

• 5

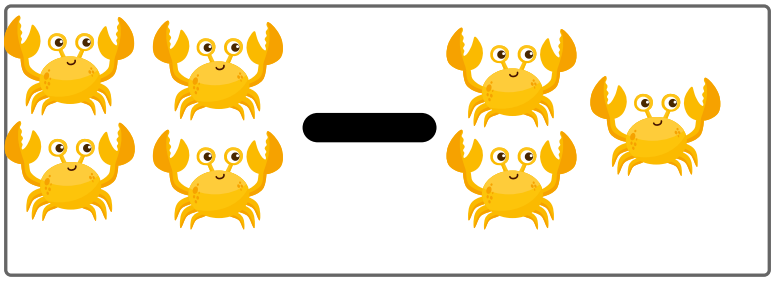

• 4

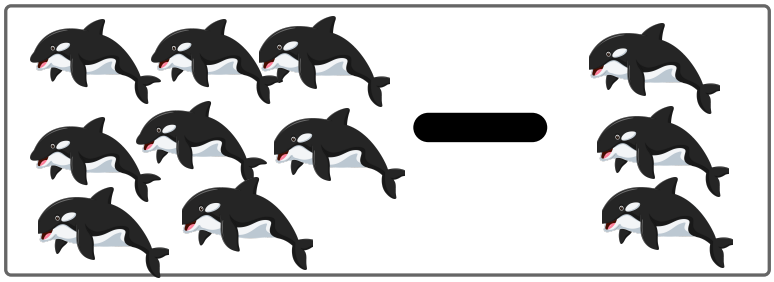

• 3

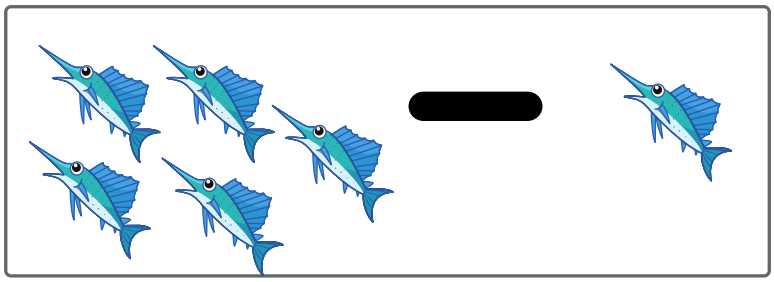

• 2

TOLAK

Gariskan pada jawapan yang betul.

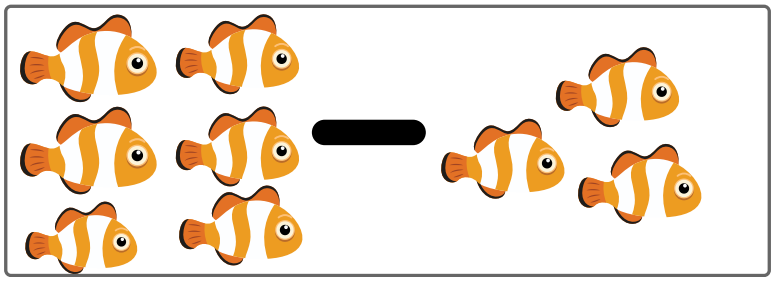

• • 0

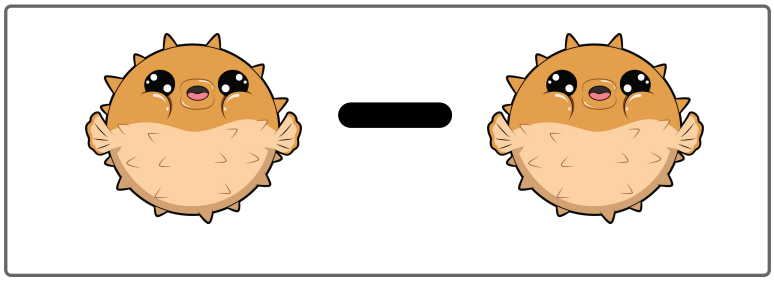

• • 1

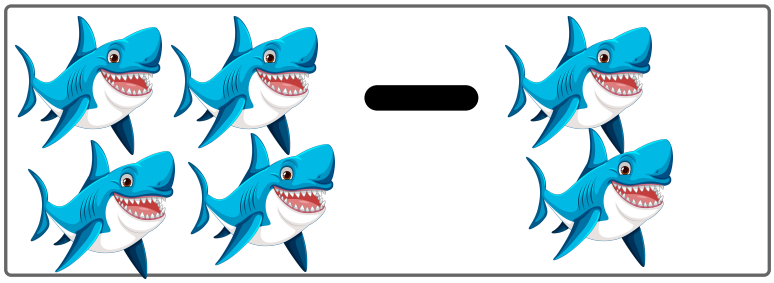

• • 6

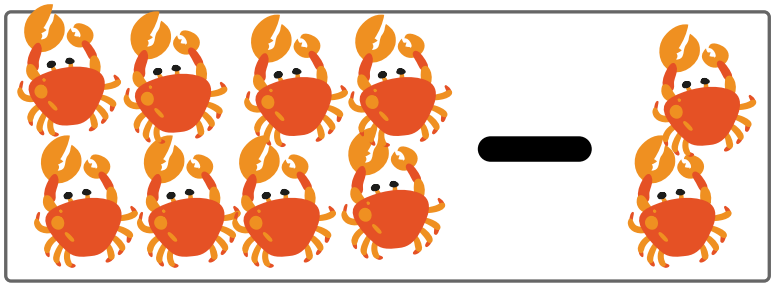

• • 3

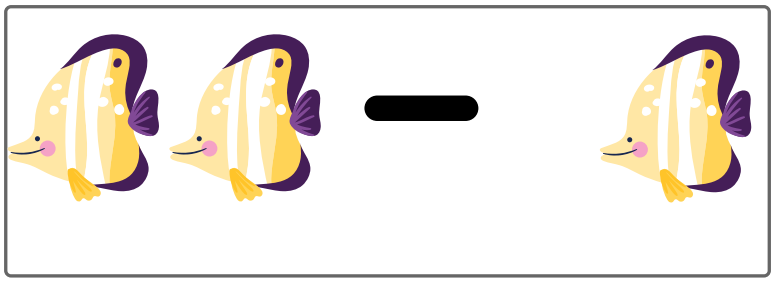

• • 2