MATEMATIK

TAHAP AWAL 3

TEMA 3.3- TAMBAH

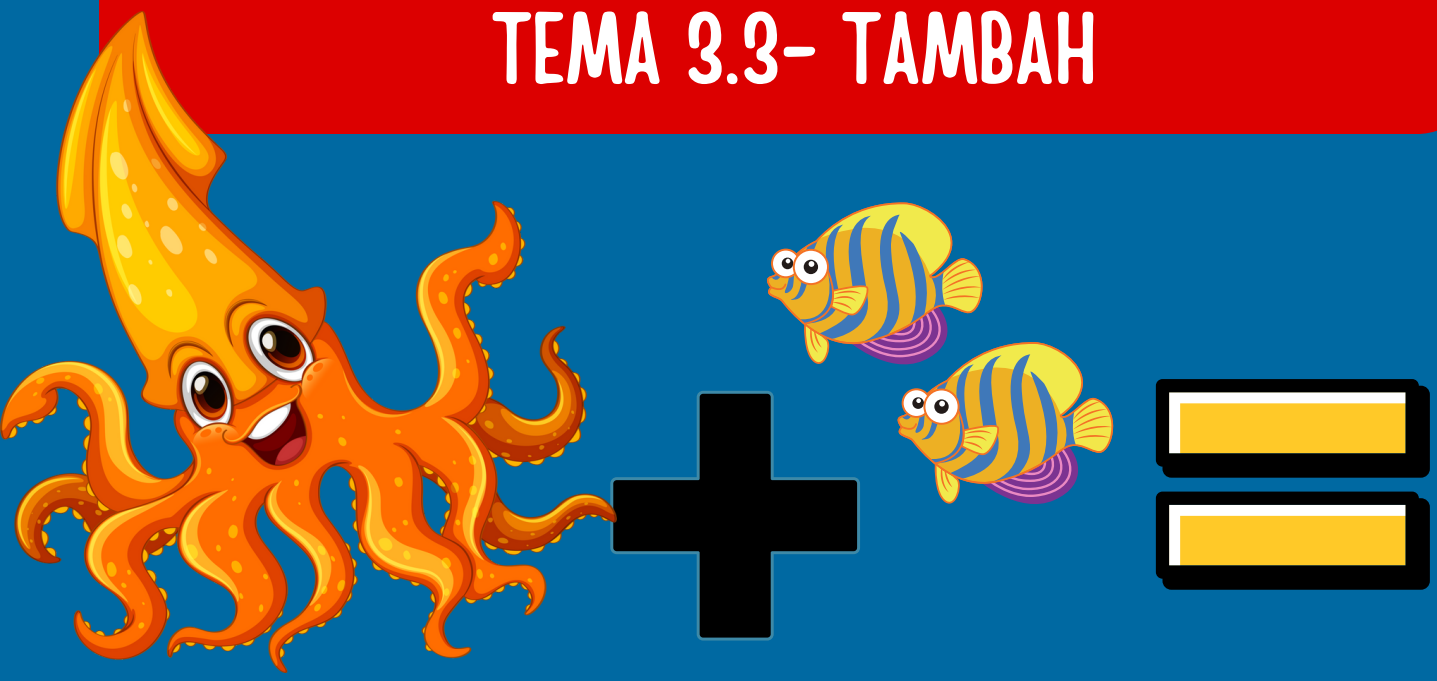

Nama : _____

TAMBAH

Gariskan pada jawapan yang betul.

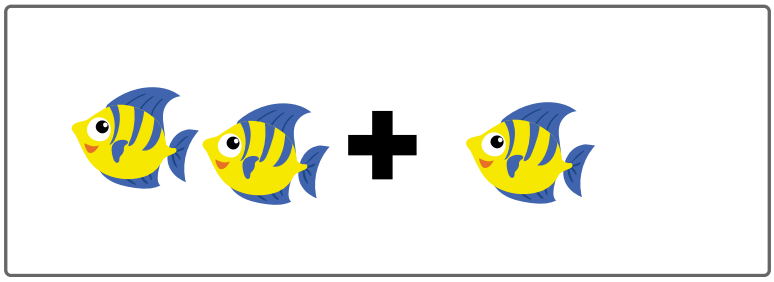

• • 5

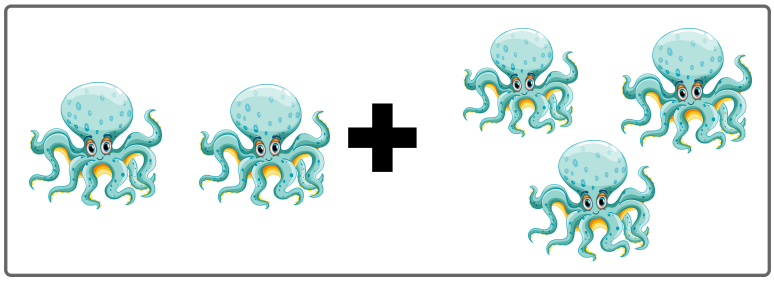

• • 6

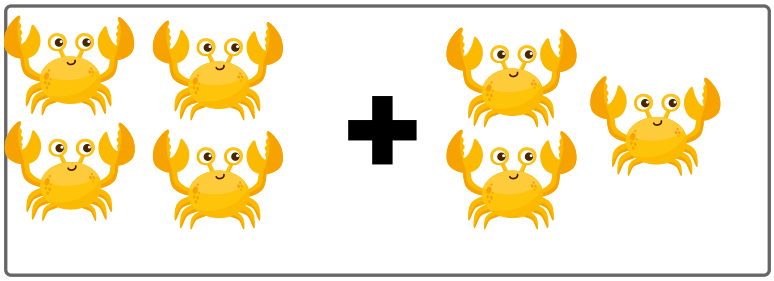

• • 8

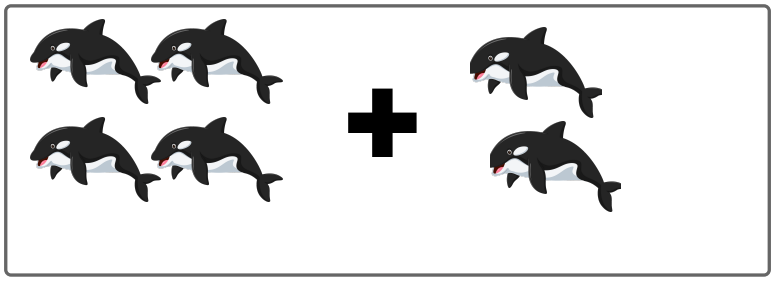

• • 3

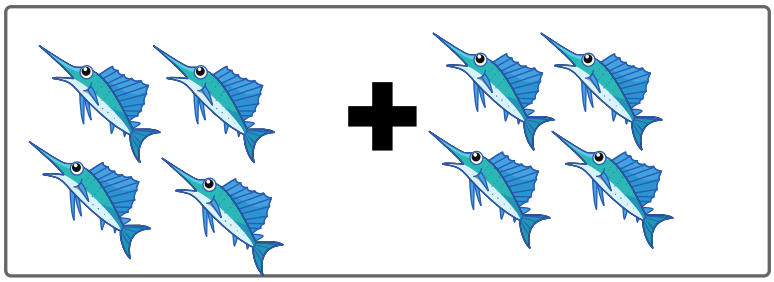

• • 7

TAMBAH

Gariskan pada jawapan yang betul.

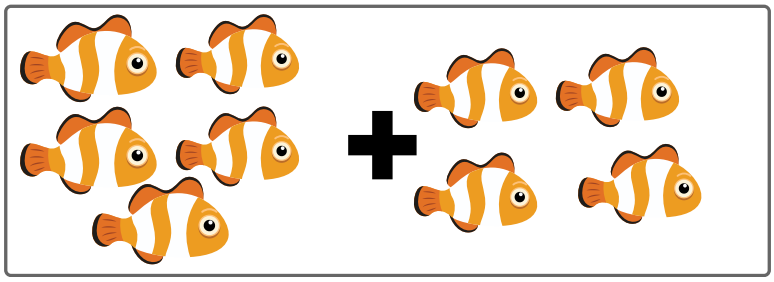

• 10

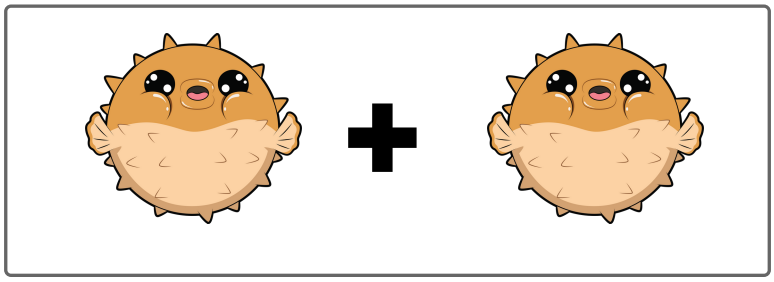

• 4

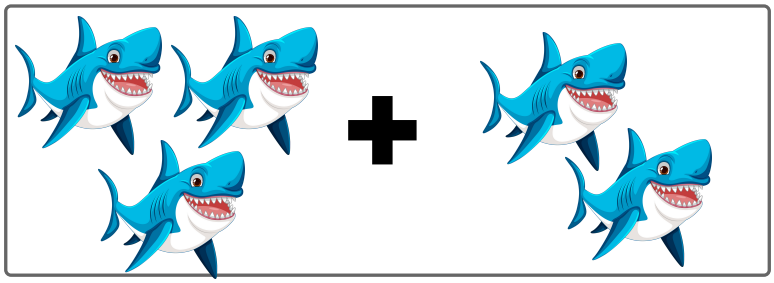

• 9

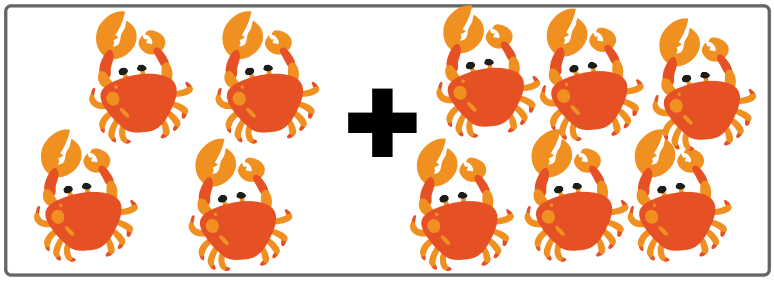

• 2

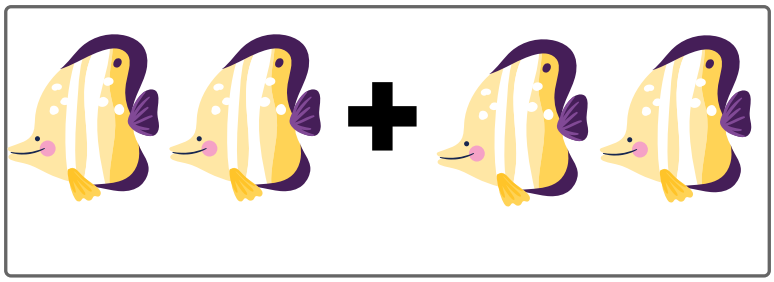

• 5