Nama: Tarikh:

TAMBAH

Hitung dan tulis jawapan yang betul.

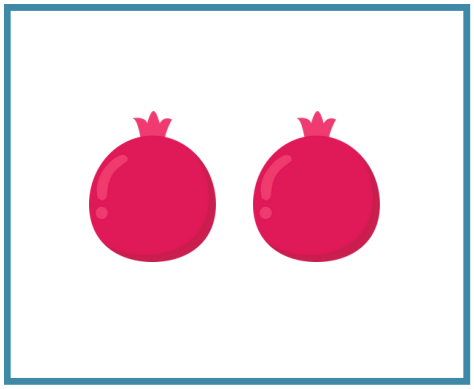
+
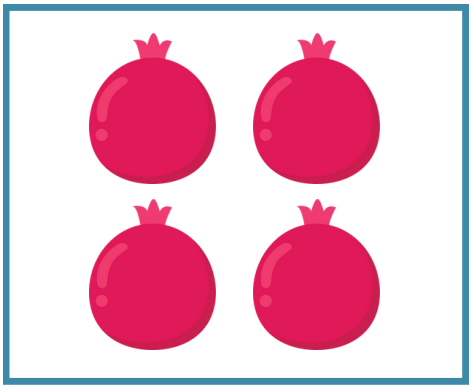
= ☐

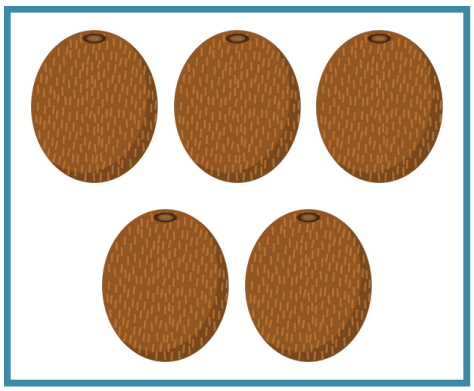
+
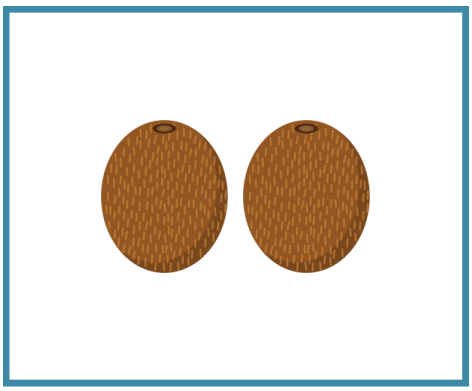
= ☐

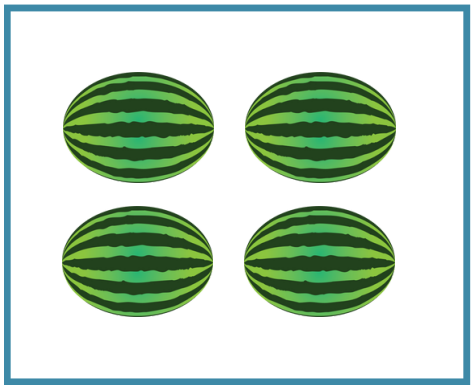
+
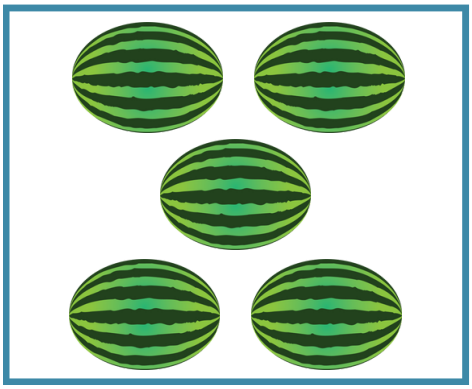
= ☐

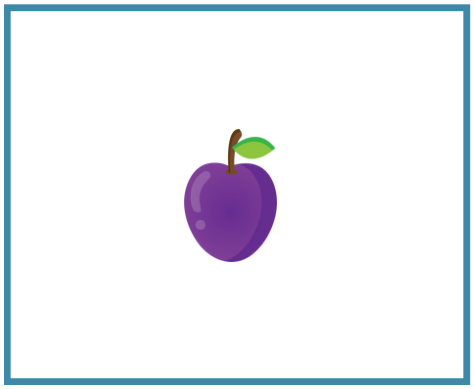
+
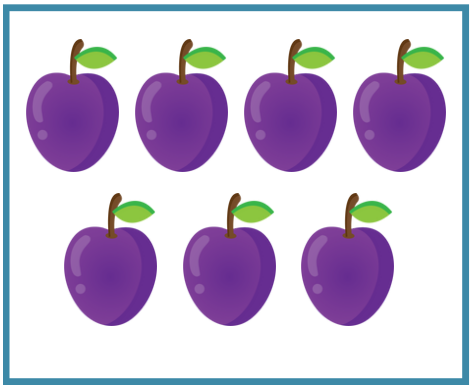
= ☐

Nama: Tarikh:

TAMBAH

Hitung dan tulis jawapan yang betul.

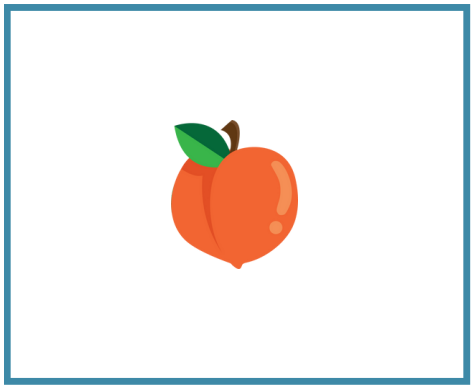
+
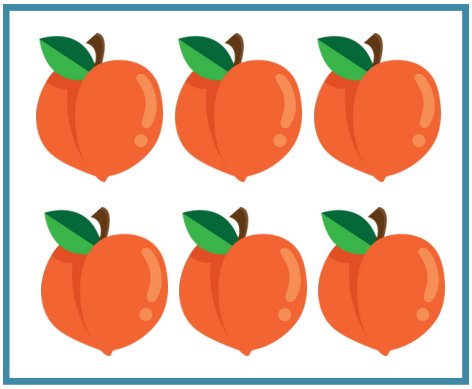
= ☐

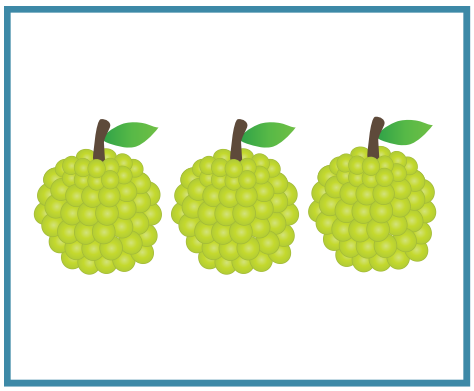
+
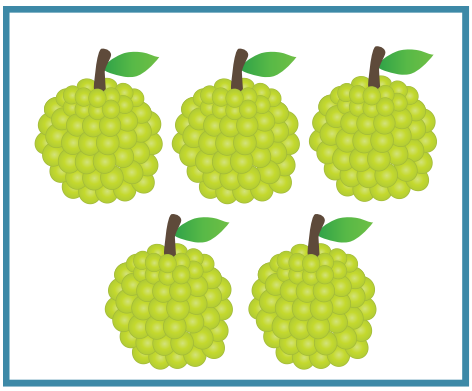
= ☐

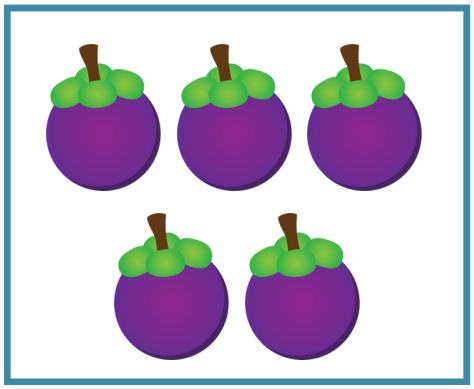
+
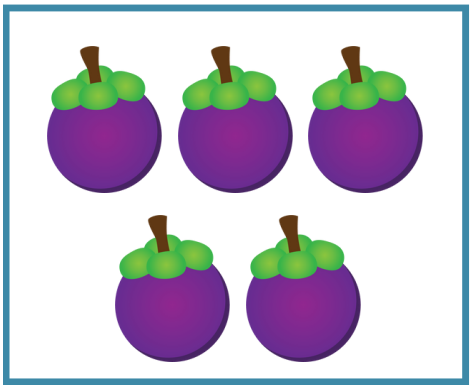
= ☐

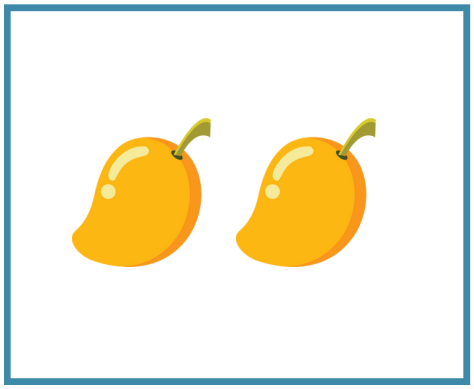
+
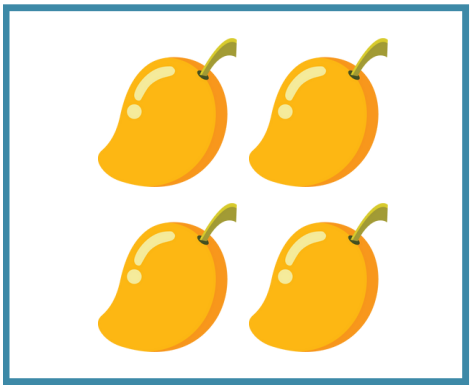
= ☐

Nama: Tarikh:

TAMBAH

Hitung dan tulis jawapan yang betul.

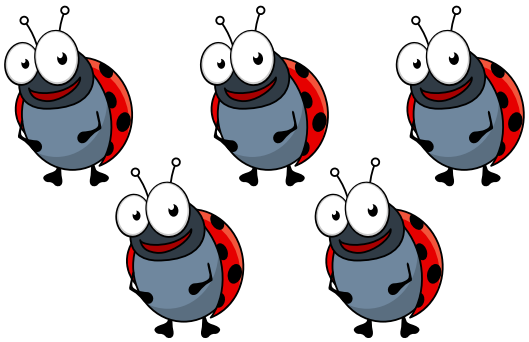

3 + 2 = _____

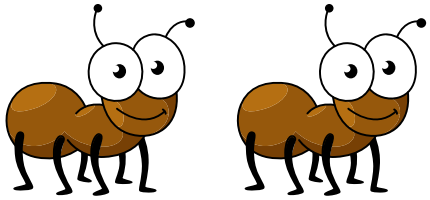

1 + 1 = _____

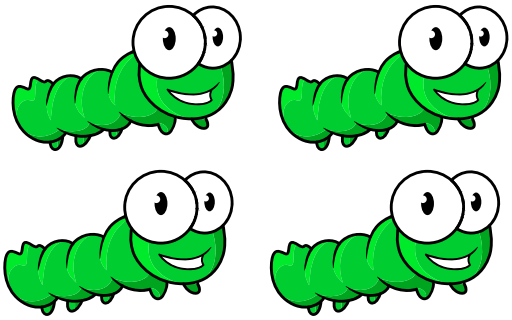

2 + 2 = _____

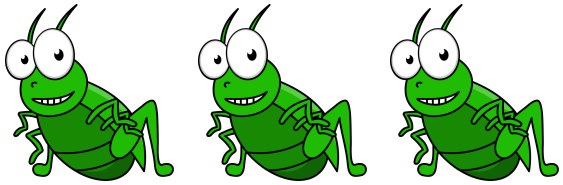

1 + 2 = _____

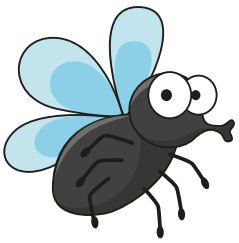

1 + 0 = _____

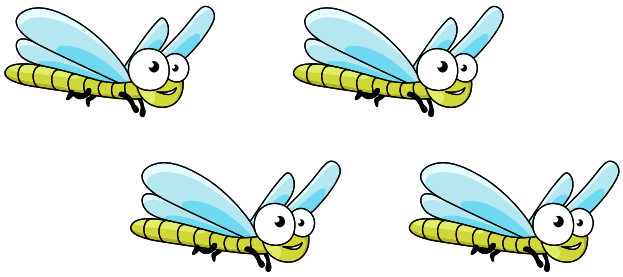

3 + 1 = _____