Mari mengira buah-buahan di bawah dan tulis angka yang betul

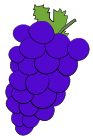	+	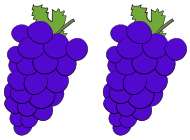	=	
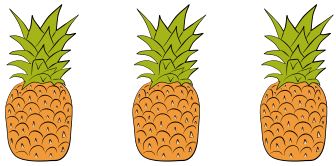	+	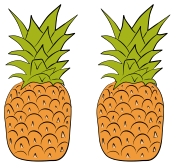	=	
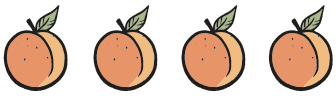	+	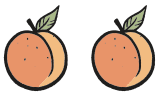	=	
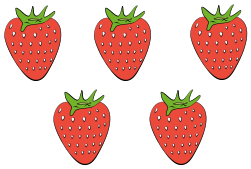	+	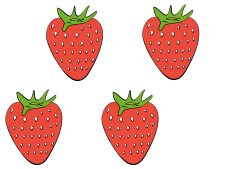	=	
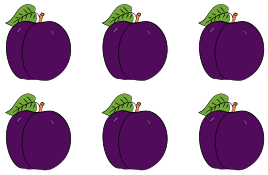	+	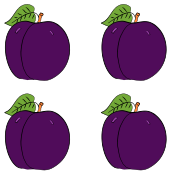	=	
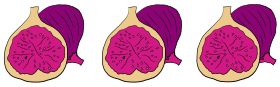	+	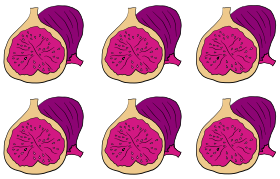	=	

BUAH-BUAHAN

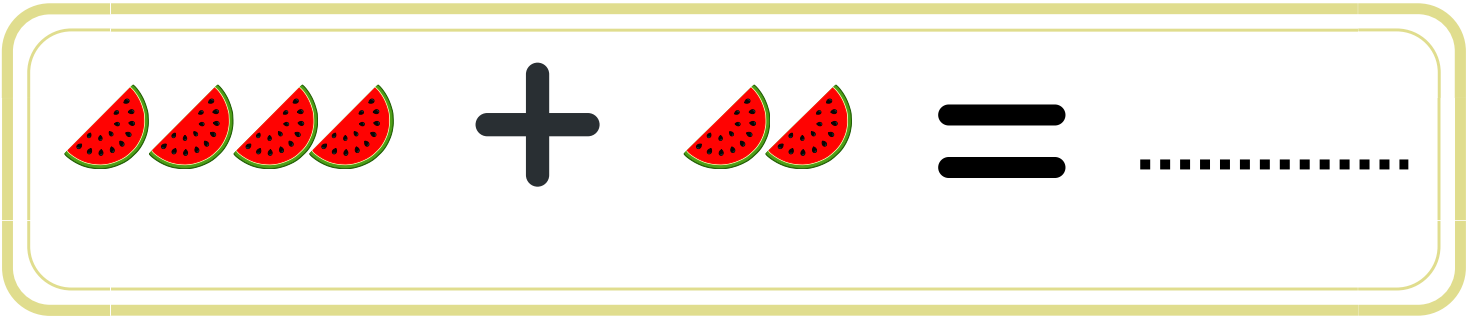

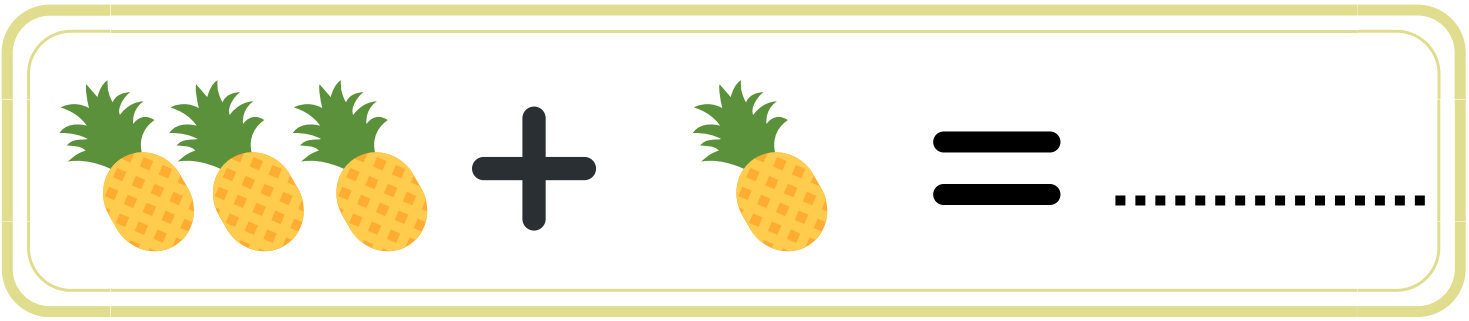

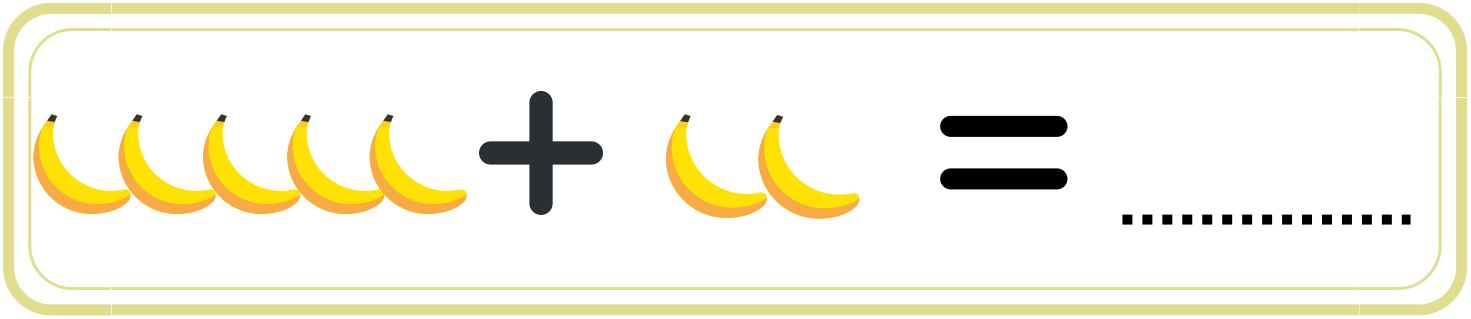

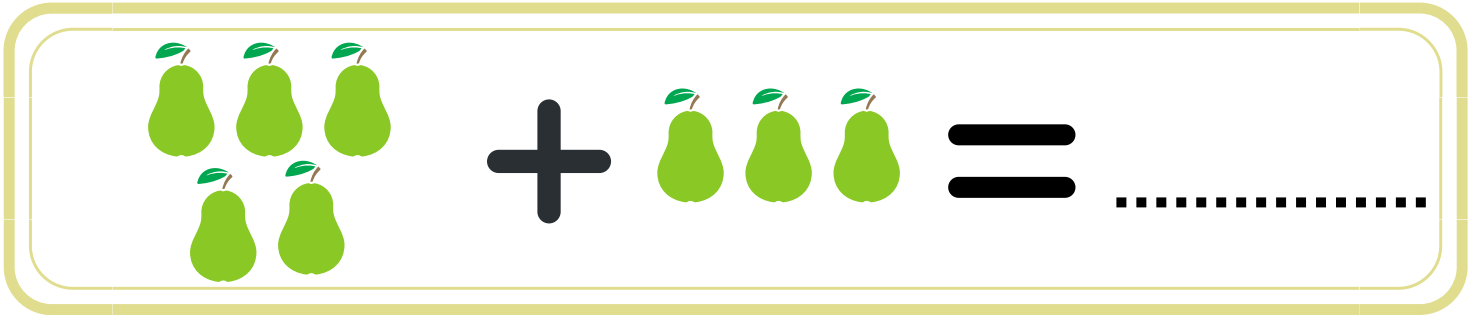

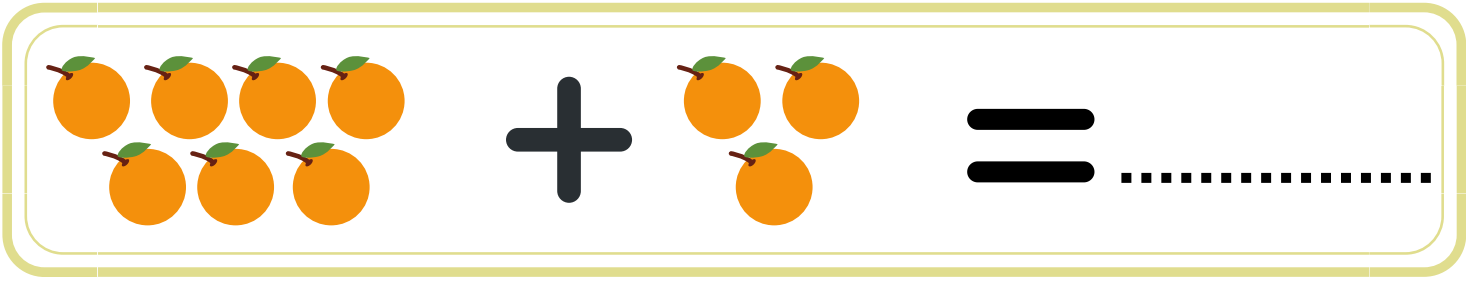

kira buah-buahan di bawah dengan betul.

BUAH-BUAHAN

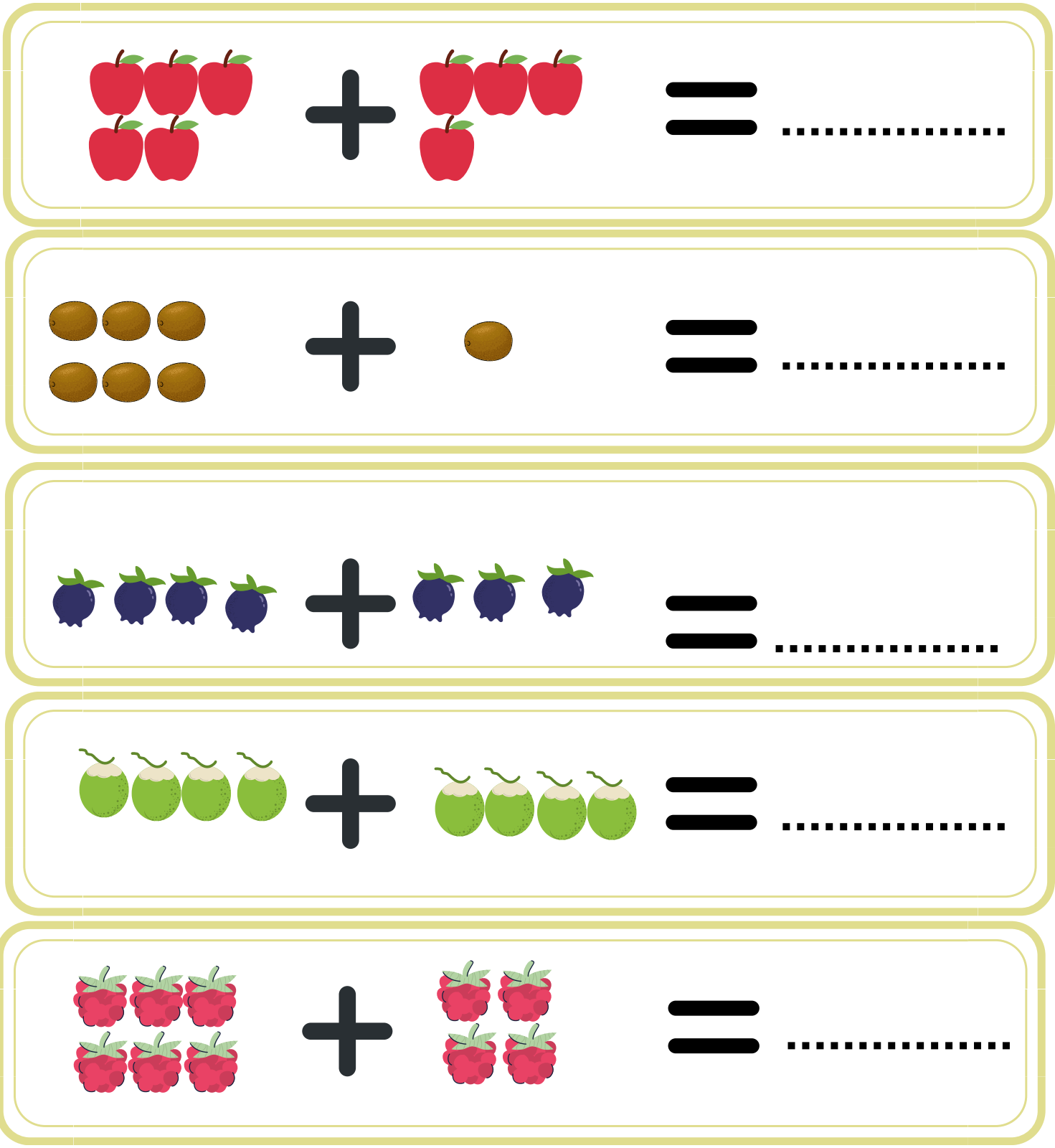

kira jumlah di bawah dan tulis jawapan yang betul